Name: 2.G.A.3 Worksheet #4A

Shade each figure for the condition.

1.

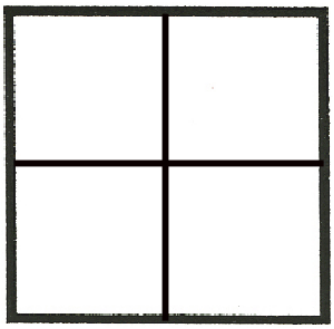

One fourth

2.

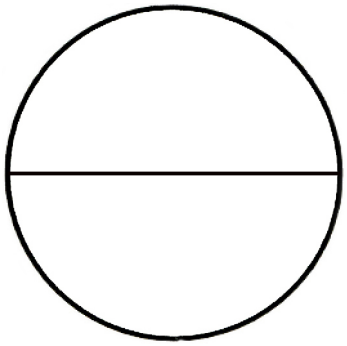

Two halves

3.

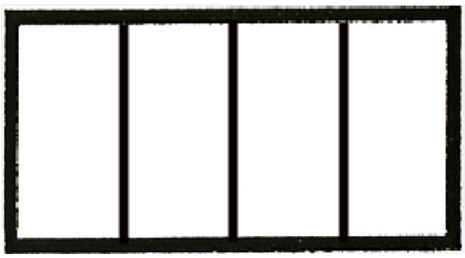

One quarter

4.

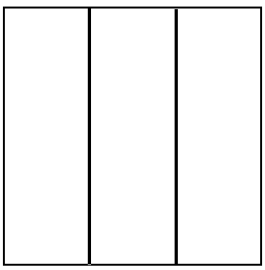

One third

5.

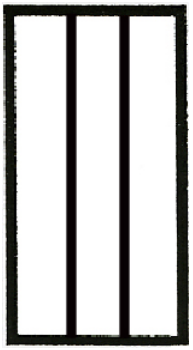

Three thirds

6.

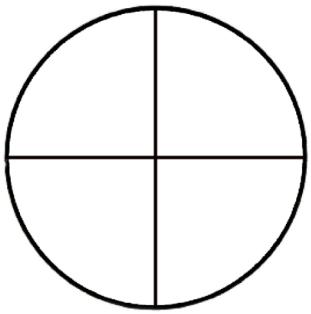

Four fourths